Master Maths 8 Worksheet 31
Perimeter

31

Name: _____

1. Find the perimeter of these shapes.

(a)

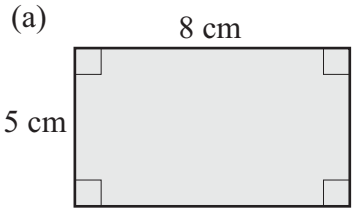

(b)

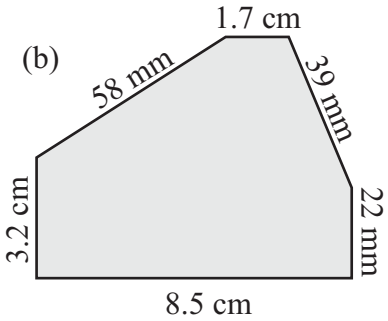

2.

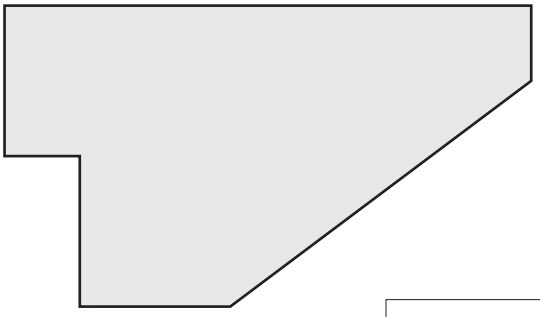

Measure the perimeter (in cm) of this shape.

3. The perimeter of a square park is 1.3 km.
What is the side length (in m) of the park?

4. A jogger knows each of her strides is 85 cm.
She jogs around a rectangular park and counts 250 strides on one side and 120 on the other side of the park.
What is the perimeter (in m) of the park?

5. Find the circumference of the following circles.
Give answers correct to one decimal place.

(a)

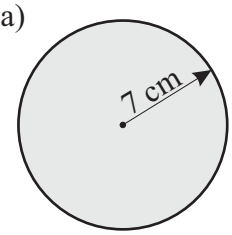

(b)

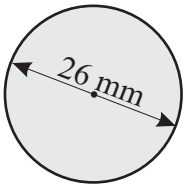

6. (a) Find the circumference of a circle with a diameter of 6.9 cm.
Give answer correct to one decimal place

(b) Find the circumference of a circle with a radius of 0.8 m.
Give answer correct to one decimal place

7.

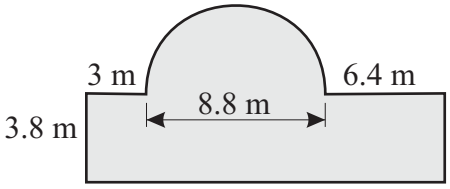

Find the perimeter of the following shape.
Give answer correct to one decimal place.

© LEADING EDUCATIONAL RESOURCES